Shapes (Perimeter)

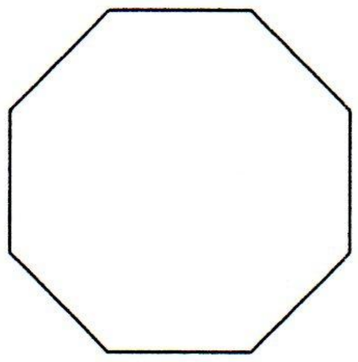

1 . What is the name of this shape:

_____

2 . If each side length of the shape above is 8cm, find its perimeter?

_____

3 . If length of each side of the above shape is 9cm, find its perimeter?

_____

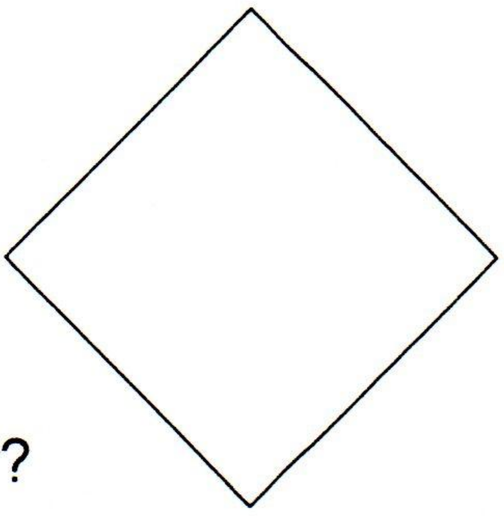

4 . What is the name of this shape?

_____

5 . If the length of each side is 6cm, find its perimeter?

_____

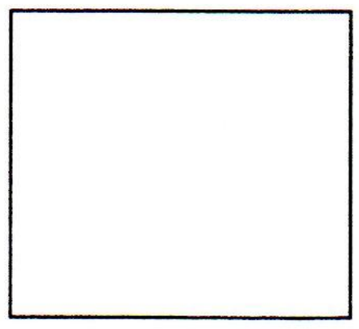

6 What is the name of this shape?

_____

7 If each side is 9cm long, find its perimeter?

_____

8 .

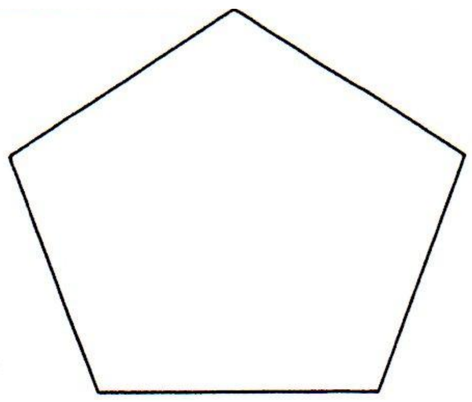

What is the name of this shape?

_____

9 . If each side is 9cm long, find its perimeter? _____

10 . If each side is 10cm long, find its perimeter? _____