# Arrange the numbers in descending order

Help Max in the forest by putting these numbers in order from highest to lowest.

1. 61 16 6 66 69

2. 25 52 12 21 30

3. 17 37 73 72 39

4. 460 604 406 664 446

5. 580 508 850 855 805