Time on the clock (minutes)

Q: Look at these clocks and write down how many minutes these are:

1. **From** 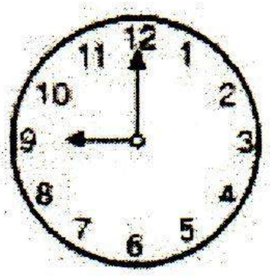 **to** 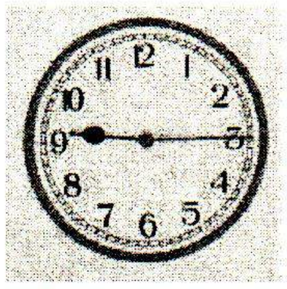 **_____minutes**

2. **From** 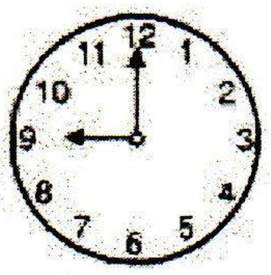 **to** 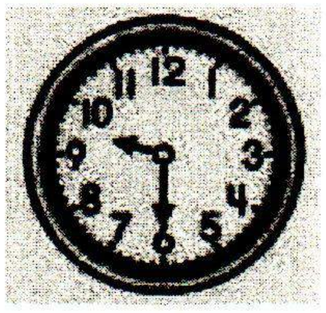 **_____minutes**

3. **From** 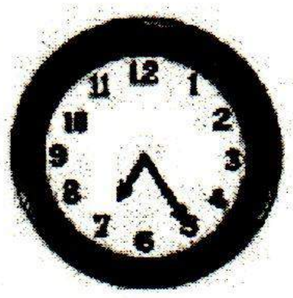 **to** 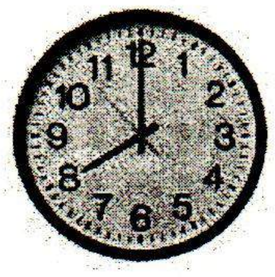 **_____minutes**

4. **From** 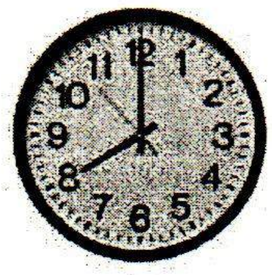 **to** 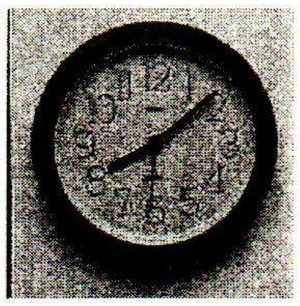 **_____minutes**

5. **From** 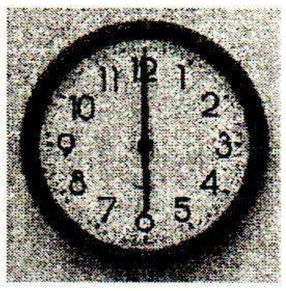 **to** 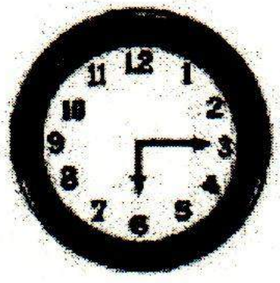 **_____minutes**

6. **From** 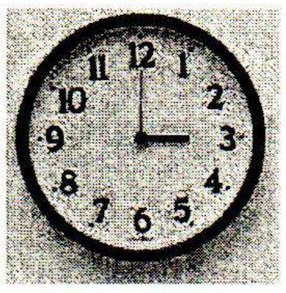 **to** 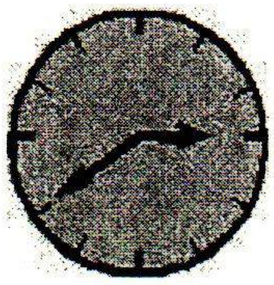 **_____minutes**

7. **From** 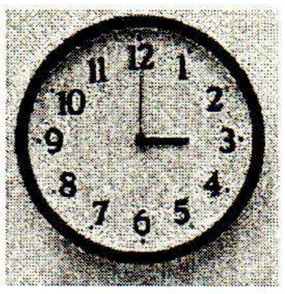 **to** 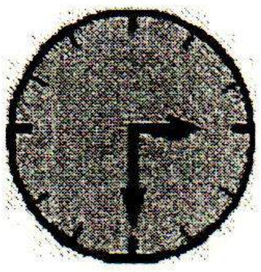 **_____minutes**

8. **From** 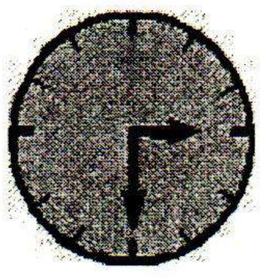 **to** 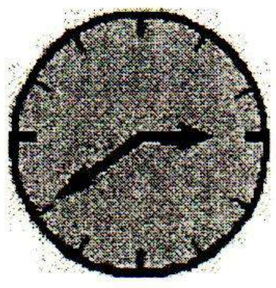 **_____minutes**